Teachingninja.in

DSSSB PRT 13 Nov 2019 Shift 3 Paper

Latest Govt Job updates

Private Job updates

Free Mock tests available

Visit - teachingninja.in

GOVT. OF NCT OF DELHI
Delhi Subordinate Services Selection Board
FC-18, Institutional Area, Karkardooma, Delhi – 110092.
www.dsssb.delhigovt.nic.in

Test Center Name	iON Digital Zone iDZ 2 Sector 62
Test Date	13/11/2019
Test Time	4:30 PM - 6:30 PM
Subject	ASSISTANT TEACHER PRIMARY

Section : **Mental Ability**

Q.1

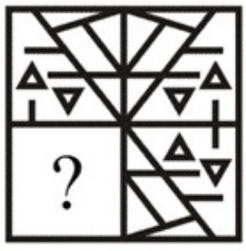

Which answer figure will complete the pattern in the question figure?

Ans

✗ 1. 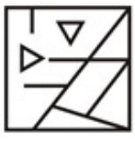

✗ 2. 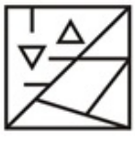

✗ 3. 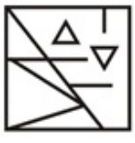

✓ 4. 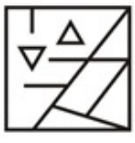

Question ID : **71939923267**

Q.2 In the following question, select the related words from the given alternatives.

Furniture : Table :: Bird : ?

Ans

✓ 1. Sparrow

✗ 2. Two

✗ 3. Frog

✗ 4. Nest

Question ID : **71939923252**

Teachingninja.in

Q.3 In the following question below are given some statements followed by some conclusions based on those statements. Taking the given statements to be true even if they seem to be at variance from commonly known facts. Read all the conclusions and then decide which of the given conclusion logically follows the given statements.

Statements:
I. No red is square.
II. Some square are rectangle.
III. No rectangle is triangle.

Conclusions:
I. Some triangle are red.
II. Some triangle are not rectangle.
III. No rectangle is red.

Ans
✗ 1. All conclusion follows
✗ 2. Only conclusion III follows
✓ 3. Only conclusion II follows
✗ 4. Both conclusion I and II follows

Question ID : **71939923259**

Q.4 Six girls G1, G2, G3, G4, G5 and G6 are sitting around a circular table facing towards the centre. G1 is sitting opposite to G3. G2 is to the immediate left of G3. G5 is sitting opposite to G6. G4 is to the immediate right of G5. Who is sitting to the immediate left of G5?

Ans
✗ 1. G2
✗ 2. G4
✓ 3. G3
✗ 4. G1

Question ID : **71939923256**

Q.5 A series is given with one term missing. Select the correct alternative from the given ones that will complete the series.

JRM, LPN, ?, PLP, RJQ

Ans
✗ 1. MNO
✗ 2. NMO
✓ 3. NNO
✗ 4. MPO

Question ID : **71939923249**

Q.6 Identify the diagram that best represents the relationship among the given classes.

Male, Father, Son

Ans
✗ 1. 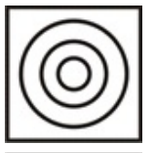
✗ 2. 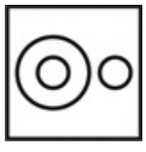

Teachingninja.in

✗ 3. 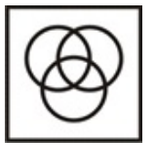

✓ 4. 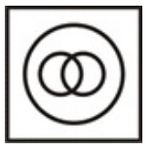

Question ID : **71939923262**

Q.7 **In the following question, select the missing number from the given series.**

47, 49, 101, 307, 1233, ?

Ans

✗ 1. 6161

✗ 2. 6185

✓ 3. 6171

✗ 4. 6165

Question ID : **71939923261**

Q.8 **In the following question, select the related letter pair from the given alternatives.**

GRO : LKX :: ?

Ans

✗ 1. RHT : WAB

✗ 2. APM : FWV

✓ 3. KLB : PEK

✗ 4. HGO : MYX

Question ID : **71939923253**

Q.9 **Point R is 10 km to the south of point T. Point R is 13 km to the west of point W. Point W is 16 km to the north of point S. Point G is 25 km to the west of point S. If point M is 21 km to the south of point R, then point G is how far from point M and point W is in which direction from point M?**

Ans

✗ 1. 18 km, South east

✗ 2. 19 km, North east

✗ 3. 13 km, South west

✓ 4. 13 km, North east

Question ID : **71939923264**

Q.10

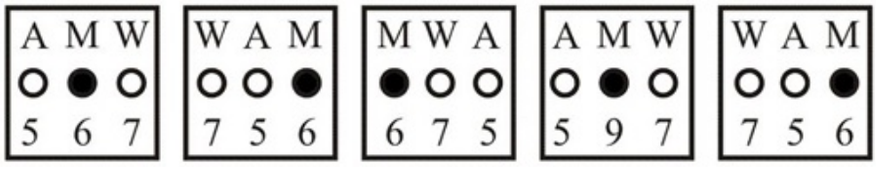

In the following question, select the wrong figure from the given series.

Ans

Teachingninja.in

✔ 1. 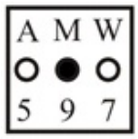

✘ 2. 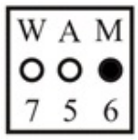

✘ 3. 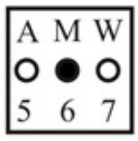

✘ 4. 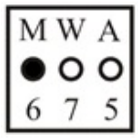

Question ID : **71939923266**

Q.11

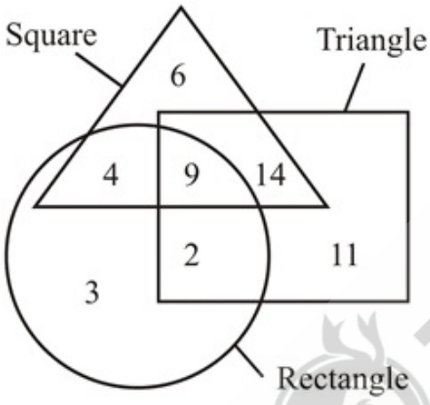

How many triangle are rectangle and square both?

Ans

✘ 1. 11

✘ 2. 13

✔ 3. 9

✘ 4. 10

Question ID : **71939923263**

Q.12 If 'A + B' means 'B is the father of A', 'A – B' means 'B is the son of A', 'A ÷ B' means 'B is the wife of A', 'A × B' means 'B is the mother of A', then which of the following statement is correct about 'P ÷ Q + R – S × T – G'?

I. Q is the sister of G.

II. P is the son in law of T.

III. S is the brother of wife of P.

Ans

✔ 1. All I, II and III

✘ 2. Only II

✘ 3. Only III

✘ 4. Both I and II

Teachingninja.in

Question ID : **71939923257**

Q.13 **A series is given with one term wrong. Select that wrong term from the given alternatives.**

GRA, MZQ, SHI, YPZ, EXQ

Ans
✗ 1. EXQ
✓ 2. MZQ
✗ 3. YPZ
✗ 4. GRA

Question ID : **71939923250**

Q.14 **In a certain code language, 'PONTS' is written as '1615142019', 'GATER' is written as '7120518'. What is the code for 'TABLE' in that code language?**

Ans
✓ 1. 2012125
✗ 2. 2021215
✗ 3. 2012145
✗ 4. 2120125

Question ID : **71939923254**

Q.15 **Marks of J, L, M, N, R and T are compared. Number of people having marks more than R are same as the number of people having marks less than M. Marks of T and L both are lesser than R but more than M. Marks of only J are more than R. If marks of T are more than L and marks of L are 112, then what can be the marks of R and N respectively?**

Ans
✓ 1. 113, 111
✗ 2. 114, 113
✗ 3. 110, 113
✗ 4. 108, 111

Question ID : **71939923255**

Q.16 **In the following question below are given some statements followed by some conclusions based on those statements. Taking the given statements to be true even if they seem to be at variance from commonly known facts. Read all the conclusions and then decide which of the given conclusion logically follows the given statements.**

Statements:
I. Some J are K.
II. No K is A.

Conclusions:
I. No A is J.
II. Some A are not K.

Ans
✗ 1. Both conclusion I and II follows
✗ 2. Only conclusion I follows
✗ 3. Neither conclusion follows
✓ 4. Only conclusion II follows

Question ID : **71939923258**

Q.17 **In the following question, select the related number from the given alternatives.**

36 : 19 :: 64 : ?

Teachingninja.in

Ans
✔ 1. 25
✘ 2. 30
✘ 3. 26
✘ 4. 49

Question ID : **71939923260**

Q.18

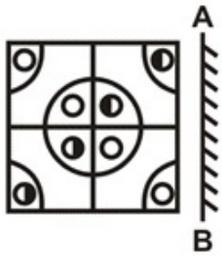

If a mirror is placed on the line AB, then which of the answer figures is the right image of the given figure?

Ans
✔ 1. 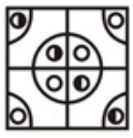
✘ 2. 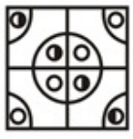
✘ 3. 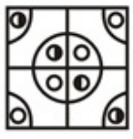
✘ 4. 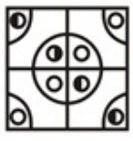

Question ID : **71939923268**

Q.19 Rajat starts walking from his home and walks straight for some time. He turns right and walks. He again turns right and walks. He finally turns right and walks. Finally he is facing towards west. In which direction he started walking initially?

Ans
✘ 1. West
✘ 2. East
✔ 3. North
✘ 4. South

Question ID : **71939923265**

Q.20 In the following question, select the related word pair from the given alternatives.

Goat : 4 :: ?

Ans
✘ 1. Dog : 5
✘ 2. 2 : Hen

Teachingninja.in

✔ 3. Eagle : 2

✘ 4. Crow : 3

Question ID : **71939923251**

Section : **General Awareness**

Q.1 Which of the following factors are considered by Commission for 'Agricultural Costs and Prices' (CACP) while determining MSP for crops?

I. Price trend in the domestic and international markets.
II. Inter-crop price parity.
III. Terms of trade between agricultural and non-agricultural sectors.
IV. Cost of production.

Ans

✘ 1. II, III, IV

✘ 2. I, III, IV

✔ 3. I, II, III, IV

✘ 4. I, II, III

Question ID : **71939923272**

Q.2 Which of the following river is a west flowing river in India?

Ans

✘ 1. Krishna River

2. Periyar river

3. Damodar river

4. Ponnaiyar river

Question ID : **71939923277**

Q.3 Which organisation/institution has developed the first Indigenous High-Temperature Fuel Cell System under "New Millennium Indian Technology Leadership Initiative (NMITLI)"?

Ans

1. IISC Bangalore

2. CSIR

3. ISRO

4. DRDO

Question ID : **71939923282**

Q.4 Which of the following classical dance form is performed in Lai Haraoba festival?

Ans

1. Odissi

2. Manipuri

3. Kathak

4. Sattriya

Question ID : **71939923270**

Q.5 Which film has won the award for 'Outstanding Artistic Achievement' at the 22nd Shanghai International Film Festival?

Ans

1. Toilet

2. Akashathinte Niram

Teachingninja.in

3. Veyil Marangal

4. Saira

Question ID : **71939923284**

Q.6 Which of the following statements regarding defects of vision in human beings is correct?

I. A person with Hypermetropia can see nearby objects clearly but cannot see distant objects distinctly.

II. A person with myopia can see distant objects clearly but cannot see nearby objects distinctly.

Ans
1. Both I and II
2. Only II
3. Only I
4. Neither I nor II

Question ID : **71939923275**

Q.7 Who is the only king in the history of the world who gave up conquest after winning a war?

Ans
1. Aurangzeb
2. Chandragupta
3. Tipu Sultan
4. Ashoka

Question ID : **71939923281**

Q.8 Veda Samaj was established in _____.

Ans
1. Madras
2. Bombay
3. Calcutta
4. Ahmedabad

Question ID : **71939923279**

Q.9 Maharashtra-Goa belt Iron ore is exported through which of the following ports in India?

Ans
1. Visakhapatnam port
2. Mangalore port
3. Kandla port
4. Marmagoa port

Question ID : **71939923276**

Q.10 Croatia Grand Chess Tour 2019 was won by _____ .

Ans
1. Maxime Vachier - Lagrave
2. Viswanathan Anand
3. Magnus Carlsen
4. Hiraku Nakamura

Question ID : **71939923288**

Teachingninja.in

Q.11 Banabhatta was the court poet of which Indian ruler?

Ans
1. Jahangir
2. Ashoka
3. Harshavardhana
4. Chandragupta

Question ID : **71939923280**

Q.12 Who became the first Indian chef to be awarded the 'Chevalier de l'Ordre du Mérite Agricoleto' by the government of France to recognise his contribution towards reinventing the gastronomic scene in India?

Ans
1. Vikas Khanna
2. Ranveer Brar
3. Priyatam Chatterjee
4. Nita Mehta

Question ID : **71939923283**

Q.13 Which cell organelle contains powerful digestive enzymes capable of breaking down all organic material?

Ans
1. Plastids
2. Vacuoles
3. Golgi apparatus
4. Lysosomes

Question ID : **71939923274**

Q.14 Which country has won the finals of 2019 women's FIH Series hockey tournament?

Ans
1. Australia
2. Belgium
3. Netherlands
4. India

Question ID : **71939923287**

Q.15 The element having tetra-atomic atomicity is _____ .

Ans
1. Helium
2. Nitrogen
3. Phosphorous
4. Chlorine

Question ID : **71939923273**

Q.16 14-day treasury Bills of the government are issued by RBI to _____ .

I. State governments only

II. Indian citizen only

Ans
1. Both I and II
2. Only I
3. Neither I nor II

Teachingninja.in

4. Only II

Question ID : **71939923271**

Q.17 Which Schedule of the Indian constitution deals with allocation of seats in the council of states to the states and union territories?

Ans
1. Fourth Schedule
2. Third Schedule
3. Second Schedule
4. Ninth Schedule

Question ID : **71939923286**

Q.18 'X' is a type of soil that is sticky when wet and difficult to work on unless tilled immediately after the first shower or during the pre-monsoon period.

Identify 'X'.

Ans
1. Arid Soil
2. Red and Yellow Soils
3. Black Soil
4. Laterite Soil

Question ID : **71939923278**

Q.19 Which of the following provision under 73rd Constitutional Amendment Act is not a compulsory provision?

Ans
1. Constitution of a State Finance Commission after every 5 years to review the financial position of panchayats
2. Granting financial powers to the Panchayats
3. Indirect elections to the post of Chairperson of Panchayats at the intermediate and district levels
4. Establishment of a State Election Commission for conducting elections to the Panchayats

Question ID : **71939923285**

Q.20 Three traditional festivals, Sekrenyi, Monyu and Moatsu are associated with which of the following Indian state?

Ans
1. Nagaland
2. Manipur
3. Mizoram
4. Arunachal Pradesh

Question ID : **71939923269**

Section : **Arithmetic Ability**

Q.1 What is the value of 5 + 8 ÷ 5 × 3 + 2 × 3 – (5 – 8 + 6 × 3 ÷ 2)?

Ans
1. 21.8
2. 30
3. 9.8
4. 15.8

Teachingninja.in

Question ID : **71939923290**

Q.2 **The pie chart given below shows the number of females visiting shops on different days of a week. The number of females visiting a shop on a particular day is shown as a percentage of total number of females visiting shop on all 6 days.**

What is the central angle subtend by the sector for day D5?

Ans
1. 80°
2. 70°
3. 90°
4. 100°

Question ID : **71939923306**

Q.3 **P, Q and R alone can complete a work in 20 days, 40 days and 120 days respectively. In how many days P, Q and R together can complete the same work?**

Ans
1. 8 days
2. 10 days
3. 12 days
4. 15 days

Question ID : **71939923303**

Q.4 **After giving a discount of 16%, an article is sold at Rs. 4536. What is the marked price of this article?**

Ans
1. Rs. 5800
2. Rs. 5400
3. Rs. 6200
4. Rs. 6600

Question ID : **71939923294**

Q.5 **A solid sphere is converted into a cylindrical wire of length 32 metre. The diameter of sphere is 20 times of the diameter of the cylindrical wire. What is the radius of sphere?**

Ans
1. 6 cm
2. 6 mm
3. 12 mm
4. 6 m

Question ID : **71939923305**

Q.6 **The radius of a sphere is increased by x%. What will be the percentage increase in the curved surface area of the sphere?**

Ans
1. [x (200 + x)]/100
2. $[x^2 (200-x)]/100$
3. [x(200 – x)]/100
4. [x (200x + x)]/100

Question ID : **71939923296**

Teachingninja.in

Q.7 **Suman got 762.6 marks in an examination. If her marks are 82% of the maximum marks, then what are the maximum marks?**

Ans
1. 870
2. 910
3. 1030
4. 930

Question ID : **71939923295**

Q.8 **If Ram walks at the speed of 3 km/hr, he will reach school 6 minutes late, but if he walks at a speed of 4 km/hr, then he will reach 4 minutes before the scheduled time. What is the distance of his school from his house?**

Ans
1. 4 km
2. 3 km
3. 2 km
4. 5 km

Question ID : **71939923301**

Q.9 **The bar graph given below shows the number of students absent in an institution on different days of a week.**

What is the average number of students absent in institution on per day?

Ans
1. 21
2. 33
3. 25
4. 29

Question ID : **71939923308**

Q.10 **Two people A and B are at a distance of 400 km from each other at 5:00 a.m. A immediately starts moving towards B at a speed of 25 km/h at 9:00 a.m. B starts moving towards A at a speed of 5 km/hr. At what time will they meet?**

Ans
1. 6:00 p.m
2. 5:00 p.m
3. 9:00 p.m
4. 7:00 p.m

Question ID : **71939923302**

Q.11 **The bar graph given below shows the wheat (in tonnes) produced in a state in 5 years.**

The wheat (in tonnes) produced in year Y1 is what percentage of wheat (in tonnes) produced in year Y5?

Ans
1. 49.83 percent
2. 45.83 percent
3. 44.83 percent
4. 50.83 percent

Question ID : **71939923307**

Teachingninja.in

Q.12 **The sum of two numbers is 60 and their product is 15. What is the sum of the reciprocal of these two numbers?**

Ans
1. 5
2. 4
3. 3
4. 2

Question ID : **71939923293**

Q.13 **Total compound interest (compounding half yearly) received on a sum at the end of 1.5 years at the rate of 20% per annum is Rs. 1655. What is the sum?**

Ans
1. 5500
2. 4500
3. 5000
4. 4800

Question ID : **71939923300**

Q.14 **Rs. 846 was to be divided among X, Y and Z in the ratio of 1/5 : 1/4 : 1/3. But by mistake it was divided in the ratio of 2 : 3 : 4. What is the amount in excess received by Z?**

Ans
1. Rs. 11
2. Rs. 20
3. Rs. 22
4. Rs. 16

Question ID : **71939923299**

Q.15 **A bag contains equal number of 5 rupee, 10 rupee and 2 rupee coins. If the total amount is Rs. 646, then how many coins of each denomination are there?**

Ans
1. 38
2. 30
3. 36
4. 40

Question ID : **71939923298**

Q.16 **How many numbers are there from 295 to 500 which are completely divisible by both 3 and 5?**

Ans
1. 8
2. 17
3. 22
4. 14

Question ID : **71939923291**

Q.17 **Selling price of an article A is 25% more than its cost price. Selling price of an article B is 60% more than selling price of A and the loss incurred on selling article B at this price is 33.33%. Cost price of an article B is how much percent more/less than the cost price of an article A?**

Ans
1. 200%, more
2. 300%, more

Teachingninja.in

3. 200%, less

4. 300%, less

Question ID : **71939923297**

Q.18

Ans 1. 17/39

2. 6/13

3. 1

4. 15/17

Question ID : **71939923292**

Q.19 The area of a triangle whose sides are 2 cm, 3 cm and 4 cm is equal to the area of an equilateral triangle of side x cm. What is the value of x^4?

Ans 1. 108√70

2. 10080

3. 45

4. 75

Question ID : **71939923304**

Q.20

Ans 1. 7/3

2. 7/6

3. 13/12

4. 8/5

Question ID : **71939923289**

Section : **General English**

Q.1 Choose the word that is opposite in meaning to the given word.

Impute

Ans 1. Keen

2. Sharp

3. Defuel

4. Unequal

Question ID : **71939923318**

Q.2 Choose the word that can substitute the given sentence.

One who supervise's in the examination hall.

Ans 1. Apiary

2. Arena

3. Arsenal

4. Invigilator

Teachingninja.in

Question ID : **71939923323**

Q.3 **Improve the bracketed part of the sentence. If there is no change, choose 'No improvement'.**

She complained of (having tortured) by the police.

Ans
1. been tortured
2. No improvement
3. having been tortured
4. tortured

Question ID : **71939923312**

Q.4 **Improve the bracketed part of the sentence. If there is no change, choose 'No improvement'.**

All the students have (passed) the final examination.

Ans
1. passed on
2. No improvement
3. passed out of
4. passed away

Question ID : **71939923311**

Q.5 **Rearrange the parts of the sentence in correct order.**

P: is a kind of
Q: for his misdeed
R: narrating the story
S: confession and repentance

Ans
1. PQRS
2. SRQP
3. RPSQ
4. RPQS

Question ID : **71939923315**

Q.6 **In the following question, out of the given four alternatives, select the alternative which best expresses the meaning of the Idiom/Phrase.**

Latin and Greek

Ans
1. Unable to understand
2. Very much
3. A bribe
4. Be patient

Question ID : **71939923322**

Q.7 **In the following question, out of the given four alternatives, select the alternative which best expresses the meaning of the Idiom/Phrase.**

Give in

Ans
1. To be ready
2. Natural and simple
3. Source of irritation

Teachingninja.in

4. Surrender

Question ID : **71939923321**

Q.8 Rearrange the parts of the sentence in correct order.

P: and well written
Q: her diary
R: was an accurate
S: record of those times

Ans
1. SPRQ
2. QPRS
3. PSQR
4. QRPS

Question ID : **71939923316**

Q.9 A sentence has been given with a blank to be filled with an appropriate word. Choose the correct alternative.

The employees would like _____ a long holiday.

Ans
1. to have
2. having been
3. having to
4. have

Question ID : **71939923314**

Q.10 In the given question, four words are given out of which one word is correctly spelt. Choose the correctly spelt word.

Ans
1. Fortunate
2. Detor
3. Defaince
4. Enmety

Question ID : **71939923319**

Q.11 Find the part of the given sentence that has an error in it. If there is no error, choose 'No error'.

War was (1)/ declared against (2)/ Germany by England (3)/ No error (4)

Ans
1. 1
2. 4
3. 3
4. 2

Question ID : **71939923310**

Q.12 Choose the word that is opposite in meaning to the given word.

Opaque

Ans
1. Impose
2. Order
3. Shady

Teachingninja.in

4. Transparent

Question ID : **71939923317**

Q.13 In the given question, four words are given out of which one word is incorrectly spelt. Choose the incorrectly spelt word.

Ans
1. Committe
2. Council
3. Cigarette
4. Controller

Question ID : **71939923320**

Q.14 A sentence has been given with a blank to be filled with an appropriate word. Choose the correct alternative.

He is addicted to alcohol and exerts a bad influence _____ his family.

Ans
1. in
2. about
3. on
4. for

Question ID : **71939923313**

Q.15 Find the part of the given sentence that has an error in it. If there is no error, choose 'No error'.

They expected that (1)/ Mr. Yadav would (2)/ joined them (3)/ No error (4)

Ans
1. 4
2. 2
3. 3
4. 1

Question ID : **71939923309**

Comprehension:

Read the following passage/information carefully and answer the given questions.

In contrast to traditional analysis of minority business, the sociological analysis contends that minority business ownership is a group-level phenomenon, in that it is largely dependent upon social-group resources for its development. Specifically, this analysis indicates that support networks play a critical role in starting and maintaining minority business enterprises by providing owners with a range of assistance, from the informal encouragement of family members and friends to dependable sources of labour and clientele from the owner's ethnic group. Such self-help networks, which encourage and support ethnic minority entrepreneurs, consist of primary institutions, those closest to the individual in shaping his or her behaviour and beliefs. A major function of self-help networks is financial support. Most scholars agree that minority business owners have depended primarily on family funds and ethnic community resources for investment capital. Personal savings have been accumulated, often through frugal living habits that require sacrifices by the entire family and are thus a product of long-term family financial behaviour. Additional loans and gifts from relatives, forthcoming because of group obligation rather than narrow investment calculation, have supplemented personal savings. Individual entrepreneurs do not necessarily rely on their kin because they cannot obtain financial backing from commercial resources.

SubQuestion No : 16

Q.16 According to the passage, traditional analysis of minority business would be least likely to do which of the following?

Ans
1. To accumulate personal savings.

Teachingninja.in

2. Examine business primarily in their social contexts.

3. Focus on the maintenance of business rather than means of stating them.

4. Focus on bank loan.

Question ID : **71939923327**

Comprehension:

Read the following passage/information carefully and answer the given questions.

In contrast to traditional analysis of minority business, the sociological analysis contends that minority business ownership is a group-level phenomenon, in that it is largely dependent upon social-group resources for its development. Specifically, this analysis indicates that support networks play a critical role in starting and maintaining minority business enterprises by providing owners with a range of assistance, from the informal encouragement of family members and friends to dependable sources of labour and clientele from the owner's ethnic group. Such self-help networks, which encourage and support ethnic minority entrepreneurs, consist of primary institutions, those closest to the individual in shaping his or her behaviour and beliefs. A major function of self-help networks is financial support. Most scholars agree that minority business owners have depended primarily on family funds and ethnic community resources for investment capital. Personal savings have been accumulated, often through frugal living habits that require sacrifices by the entire family and are thus a product of long-term family financial behaviour. Additional loans and gifts from relatives, forthcoming because of group obligation rather than narrow investment calculation, have supplemented personal savings. Individual entrepreneurs do not necessarily rely on their kin because they cannot obtain financial backing from commercial resources.

SubQuestion No : 17

Q.17 Which word from the passage means the same as agreement?

Ans 1. Obligation

2. Frugal

3. Assistance

4. Clientele

Question ID : **71939923329**

Comprehension:

Read the following passage/information carefully and answer the given questions.

In contrast to traditional analysis of minority business, the sociological analysis contends that minority business ownership is a group-level phenomenon, in that it is largely dependent upon social-group resources for its development. Specifically, this analysis indicates that support networks play a critical role in starting and maintaining minority business enterprises by providing owners with a range of assistance, from the informal encouragement of family members and friends to dependable sources of labour and clientele from the owner's ethnic group. Such self-help networks, which encourage and support ethnic minority entrepreneurs, consist of primary institutions, those closest to the individual in shaping his or her behaviour and beliefs. A major function of self-help networks is financial support. Most scholars agree that minority business owners have depended primarily on family funds and ethnic community resources for investment capital. Personal savings have been accumulated, often through frugal living habits that require sacrifices by the entire family and are thus a product of long-term family financial behaviour. Additional loans and gifts from relatives, forthcoming because of group obligation rather than narrow investment calculation, have supplemented personal savings. Individual entrepreneurs do not necessarily rely on their kin because they cannot obtain financial backing from commercial resources.

SubQuestion No : 18

Q.18 The passage best supports which of the following statements?

Ans 1. Minority groups have developed a range of alternatives to standard financing of business ventures.

2. Successful minority-owned businesses succeed primarily because of the potential strengths of their founders.

3. The financial institutions founded by various ethnic groups owe their success to their unique formal organisation.

4. Self-help networks have been effective in helping entrepreneurs primarily in the last 50 years.

Teachingninja.in

Question ID : **71939923326**

Comprehension:

Read the following passage/information carefully and answer the given questions.

In contrast to traditional analysis of minority business, the sociological analysis contends that minority business ownership is a group-level phenomenon, in that it is largely dependent upon social-group resources for its development. Specifically, this analysis indicates that support networks play a critical role in starting and maintaining minority business enterprises by providing owners with a range of assistance, from the informal encouragement of family members and friends to dependable sources of labour and clientele from the owner's ethnic group. Such self-help networks, which encourage and support ethnic minority entrepreneurs, consist of primary institutions, those closest to the individual in shaping his or her behaviour and beliefs. A major function of self-help networks is financial support. Most scholars agree that minority business owners have depended primarily on family funds and ethnic community resources for investment capital. Personal savings have been accumulated, often through frugal living habits that require sacrifices by the entire family and are thus a product of long-term family financial behaviour. Additional loans and gifts from relatives, forthcoming because of group obligation rather than narrow investment calculation, have supplemented personal savings. Individual entrepreneurs do not necessarily rely on their kin because they cannot obtain financial backing from commercial resources.

SubQuestion No : 19

Q.19 Which of the following illustrates the working of a self-help support network?

Ans

1. The local government in a small city sets up a programme that helps teenagers find their jobs and a neighbourhood based fraternal organisation develops an on-the-job training programme.
2. Individual entrepreneurs do not necessarily rely on their kin.
3. A neighbourhood based fraternal organisation develops an, on-the-job training programme.
4. The local government in a small city sets up a programme that helps teenagers find their jobs.

Question ID : **71939923325**

Comprehension:

Read the following passage/information carefully and answer the given questions.

In contrast to traditional analysis of minority business, the sociological analysis contends that minority business ownership is a group-level phenomenon, in that it is largely dependent upon social-group resources for its development. Specifically, this analysis indicates that support networks play a critical role in starting and maintaining minority business enterprises by providing owners with a range of assistance, from the informal encouragement of family members and friends to dependable sources of labour and clientele from the owner's ethnic group. Such self-help networks, which encourage and support ethnic minority entrepreneurs, consist of primary institutions, those closest to the individual in shaping his or her behaviour and beliefs. A major function of self-help networks is financial support. Most scholars agree that minority business owners have depended primarily on family funds and ethnic community resources for investment capital. Personal savings have been accumulated, often through frugal living habits that require sacrifices by the entire family and are thus a product of long-term family financial behaviour. Additional loans and gifts from relatives, forthcoming because of group obligation rather than narrow investment calculation, have supplemented personal savings. Individual entrepreneurs do not necessarily rely on their kin because they cannot obtain financial backing from commercial resources.

SubQuestion No : 20

Q.20 Which of the following means the same as accumulated?

Ans

1. Decrease
2. Acquire
3. Reduction
4. Dispersal

Question ID : **71939923328**

Teachingninja.in

Section : **General Hindi**

Q.1 दिए गए शब्द का उपसर्ग ज्ञात कीजिए।

अत्याचार

Ans
1. अ
2. अत्या
3. अत्
4. अति

Question ID : **71939923332**

Q.2 दिए गए रिक्तस्थान में उपयुक्त विराम चिह्न का चयन कीजिए।

बाप रे _____ पिताजी आ गए _____

Ans
1. " " ।
2. ; ,
3. ! ।
4. , !

Question ID : **71939923344**

Q.3 दिए गए वाक्य में कौन सा शब्द परसर्ग है ज्ञात कीजिए।

राजू ने खिलौना खरीदा।

Ans
1. खरीदा
2. खिलौना
3. राजू
4. ने

Question ID : **71939923338**

Q.4 दिए गए शब्दों में से पुल्लिंग ज्ञात कीजिए।

Ans
1. योगिनी
2. पृथ्वी
3. देवनागरी
4. कंबल

Question ID : **71939923340**

Q.5 दिए गए श्रुतिसम भिन्नार्थक शब्द का अर्थ ज्ञात कीजिए।

आचार

Ans
1. आचरण
2. सब्जियाँ
3. फल
4. सब्जियों को मिलाकर बनाने वाली सामग्री

Question ID : **71939923335**

Q.6 दिए गए विराम चिह्न में से उद्धरण चिह्नों का ज्ञात कीजिए।

Teachingninja.in

Ans 1. “ ”

2. !

3. :

4. ?

Question ID : **71939923341**

Q.7 दिए गए शब्द का समास ज्ञात कीजिए।

नवरात्र

Ans 1. द्विगु समास

2. द्वंद्व समास

3. तत्पुरूष समास

4. बहुब्रीहि समास

Question ID : **71939923331**

Q.8 दिए गए वाक्य में वाच्य ज्ञात कीजिए।

दीपक द्वारा आम खाया जाता है।

Ans 1. कर्मवाच्य

2. भाववाच्य

3. सरल

4. कर्तृवाच्य

Question ID : **71939923339**

Q.9 दिए गए रिक्तस्थान में वाक्य के अनुसार सही वर्तनी वाला शब्द ज्ञात कीजिए।

यह पुस्तक तो बहुत _____ है।

Ans 1. मँहगी

2. महांगी

3. महंगी

4. महँगी

Question ID : **71939923336**

Q.10 दिए गए वाक्यों में से शुद्ध वाक्य ज्ञात कीजिए।

Ans 1. नौकरी करी जहाज पर मैं।

2. जहाज मैं नौकरी करता था एक पर।

3. मैं जहाज़ की नौकरी को पर करता था।

4. मैं एक जहाज़ पर नौकरी करता था।

Question ID : **71939923337**

Q.11 दिए गए मुहावरे का अर्थ ज्ञात कीजिए।

‘मन मैला करना’

Ans 1. विमुख होना

2. ठोस जवाब देना

3. मनचाही वस्तु पाना

Teachingninja.in

4. अप्रसन्न होना

Question ID : **71939923342**

Q.12 दिए गए शब्द का पर्यायवाची ज्ञात कीजिए।

रोशनी

Ans
1. आकृति
2. शैली
3. माल
4. आलोक

Question ID : **71939923333**

Q.13 दिए गए शब्द का विलोम शब्द ज्ञात कीजिए।

अनुरक्त

Ans
1. उर्पयुक्त
2. आर्यत
3. अतिरिक्त
4. विरक्त

Question ID : **71939923334**

Q.14 दिए गए शब्द की संधि विच्छेद ज्ञात कीजिए।

निष्कपट

Ans
1. निष + कपाट
2. निष + अपट
3. नीः + कप्ट
4. निः + कपट

Question ID : **71939923330**

Q.15 दिए गए रिक्तस्थान में उपयुक्त मुहावरे का चयन कीजिए।

मिठाई देखकर उसके _____ आया।

Ans
1. मुँह मोड़ना
2. मुँह देखी कहना
3. मुँह में पानी
4. मुँह काला करना

Question ID : **71939923343**

Comprehension:

एक गद्यांश दिया गया है। गद्यांश के आधार पर प्रश्न दिए गए हैं। गद्यांश को ध्यानपूर्वक पढ़ें तथा प्रत्येक प्रश्न के चार विकल्पों में से सही विकल्प चुने।

बेहतर शिक्षा सभी के लिए जीवन में आगे बढ़ने और सफलता प्राप्त करने के लिए बहुत आवश्यक है। यह हम में आत्मविश्वास विकसित करने के साथ ही हमारे व्यक्तित्व निर्माण में भी सहायता करती है। स्कूली शिक्षा जीवन में महान भूमिका निभाती है। पूरे शिक्षा तंत्र को प्राथमिक शिक्षा, माध्यमिक शिक्षा और उच्च शिक्षा जैसे तीन भागों में बाँटा गया है। शिक्षा के सभी स्तर अपना एक विशेष महत्तव व स्थान रखते हैं। आज के इस प्रतियोगी संसार में, सभी के लिए शिक्षा प्राप्त करना बहुत आवश्यक है। उच्च शिक्षा का महत्व नौकरी और अच्छा पद प्राप्त करने के लिए बहुत अधिक बढ़ गया है।

Teachingninja.in

उचित शिक्षा भविष्य में आगे बढ़ने के लिए बहुत से रास्तों का निर्माण करती है। यह हमारे ज्ञान के स्तर, तकनीकी कौशल और नौकरी में उच्च पद को प्राप्त करने के द्वारा हमें सामाजिक, मानसिक और बौद्धिक रुप से मजबूत बनाती है। हरेक बच्चा अपने जीवन में कुछ अलग करने का सपना रखता है। शिक्षा लोगों के मस्तिष्क को उच्च स्तर पर विकसित करने का कार्य करती है और समाज में लोगों के बीच सभी भेदभावों को हटाने में मदद करती है। शिक्षा हमें अच्छा अध्ययन कर्ता बनने में मदद करती है और जीवन के हर पहलू को समझने के लिए सूझ-बूझ को विकसित करती है। शिक्षा सभी मानव अधिकारों, सामाजिक अधिकारों, देश के प्रति कर्तव्यों और दायित्वों को समझने में भी हमारी सहायता करती है। शिक्षा का हमारे जीवन में अत्याधिक महत्तव है।

SubQuestion No : 16

Q.16 उपर्युक्त गद्यांश का उपयुक्त शीर्षक क्या होगा?

Ans
1. बेरोजगारी के अवसर
2. शिक्षा का महत्तव
3. शिक्षकों का महत्तव
4. रोजगार का महत्तव

Question ID : **71939923350**

Comprehension:

एक गद्यांश दिया गया है। गद्यांश के आधार पर प्रश्न दिए गए हैं। गद्यांश को ध्यानपूर्वक पढ़ें तथा प्रत्येक प्रश्न के चार विकल्पों में से सही विकल्प चुने।

बेहतर शिक्षा सभी के लिए जीवन में आगे बढ़ने और सफलता प्राप्त करने के लिए बहुत आवश्यक है। यह हम में आत्मविश्वास विकसित करने के साथ ही हमारे व्यक्तित्व निर्माण में भी सहायता करती है। स्कूली शिक्षा जीवन में महान भूमिका निभाती है। पूरे शिक्षा तंत्र को प्राथमिक शिक्षा, माध्यमिक शिक्षा और उच्च शिक्षा जैसे तीन भागों में बाँटा गया है। शिक्षा के सभी स्तर अपना एक विशेष महत्तव व स्थान रखते हैं। आज के इस प्रतियोगी संसार में, सभी के लिए शिक्षा प्राप्त करना बहुत आवश्यक है। उच्च शिक्षा का महत्व नौकरी और अच्छा पद प्राप्त करने के लिए बहुत अधिक बढ़ गया है। उचित शिक्षा भविष्य में आगे बढ़ने के लिए बहुत से रास्तों का निर्माण करती है। यह हमारे ज्ञान के स्तर, तकनीकी कौशल और नौकरी में उच्च पद को प्राप्त करने के द्वारा हमें सामाजिक, मानसिक और बौद्धिक रुप से मजबूत बनाती है। हरेक बच्चा अपने जीवन में कुछ अलग करने का सपना रखता है। शिक्षा लोगों के मस्तिष्क को उच्च स्तर पर विकसित करने का कार्य करती है और समाज में लोगों के बीच सभी भेदभावों को हटाने में मदद करती है। शिक्षा हमें अच्छा अध्ययन कर्ता बनने में मदद करती है और जीवन के हर पहलू को समझने के लिए सूझ-बूझ को विकसित करती है। शिक्षा सभी मानव अधिकारों, सामाजिक अधिकारों, देश के प्रति कर्तव्यों और दायित्वों को समझने में भी हमारी सहायता करती है। शिक्षा का हमारे जीवन में अत्याधिक महत्तव है।

SubQuestion No : 17

Q.17 शिक्षा के माध्यम से क्या विकसित करने में सहायता मिलती है?

Ans
1. अच्छा पद
2. बेहतर शिक्षा
3. अपराध
4. आत्मविश्वास

Question ID : **71939923349**

Comprehension:

एक गद्यांश दिया गया है। गद्यांश के आधार पर प्रश्न दिए गए हैं। गद्यांश को ध्यानपूर्वक पढ़ें तथा प्रत्येक प्रश्न के चार विकल्पों में से सही विकल्प चुने।

बेहतर शिक्षा सभी के लिए जीवन में आगे बढ़ने और सफलता प्राप्त करने के लिए बहुत आवश्यक है। यह हम में आत्मविश्वास विकसित करने के साथ ही हमारे व्यक्तित्व निर्माण में भी सहायता करती है। स्कूली शिक्षा जीवन में महान भूमिका निभाती है। पूरे शिक्षा तंत्र को प्राथमिक शिक्षा, माध्यमिक शिक्षा और उच्च शिक्षा जैसे तीन भागों में बाँटा गया है। शिक्षा के सभी स्तर अपना एक विशेष महत्तव व स्थान रखते हैं। आज के इस प्रतियोगी संसार में, सभी के लिए शिक्षा प्राप्त करना बहुत आवश्यक है। उच्च शिक्षा का महत्व नौकरी और अच्छा पद प्राप्त करने के लिए बहुत अधिक बढ़ गया है। उचित शिक्षा भविष्य में आगे बढ़ने के लिए बहुत से रास्तों का निर्माण करती है। यह हमारे ज्ञान के स्तर, तकनीकी कौशल और नौकरी में उच्च पद को प्राप्त करने के द्वारा हमें सामाजिक, मानसिक और बौद्धिक रुप से मजबूत बनाती है। हरेक बच्चा अपने जीवन में कुछ अलग करने का सपना रखता है। शिक्षा लोगों के मस्तिष्क को उच्च स्तर पर विकसित करने का कार्य करती है और समाज में लोगों के बीच सभी भेदभावों को हटाने में मदद करती है। शिक्षा हमें अच्छा अध्ययन कर्ता बनने में मदद करती है और जीवन के हर पहलू को समझने के लिए सूझ-बूझ को विकसित करती है। शिक्षा सभी मानव अधिकारों, सामाजिक अधिकारों, देश के प्रति कर्तव्यों और दायित्वों को समझने में भी हमारी सहायता करती है। शिक्षा का हमारे जीवन में अत्याधिक महत्तव है।

SubQuestion No : 18

Teachingninja.in

Q.18 उच्च शिक्षा क्या प्राप्त करने में सहायक है?

Ans
1. नौकरी
2. भूखमरी
3. बेरोजगारी
4. सपने

Question ID : **71939923347**

Comprehension:

एक गद्यांश दिया गया है। गद्यांश के आधार पर प्रश्न दिए गए हैं। गद्यांश को ध्यानपूर्वक पढ़ें तथा प्रत्येक प्रश्न के चार विकल्पों में से सही विकल्प चुने।

बेहतर शिक्षा सभी के लिए जीवन में आगे बढ़ने और सफलता प्राप्त करने के लिए बहुत आवश्यक है। यह हम में आत्मविश्वास विकसित करने के साथ ही हमारे व्यक्तित्व निर्माण में भी सहायता करती है। स्कूली शिक्षा जीवन में महान भूमिका निभाती है। पूरे शिक्षा तंत्र को प्राथमिक शिक्षा, माध्यमिक शिक्षा और उच्च शिक्षा जैसे तीन भागों में बाँटा गया है। शिक्षा के सभी स्तर अपना एक विशेष महत्तव व स्थान रखते हैं। आज के इस प्रतियोगी संसार में, सभी के लिए शिक्षा प्राप्त करना बहुत आवश्यक है। उच्च शिक्षा का महत्व नौकरी और अच्छा पद प्राप्त करने के लिए बहुत अधिक बढ़ गया है। उचित शिक्षा भविष्य में आगे बढ़ने के लिए बहुत से रास्तों का निर्माण करती है। यह हमारे ज्ञान के स्तर, तकनीकी कौशल और नौकरी में उच्च पद को प्राप्त करने के द्वारा हमें सामाजिक, मानसिक और बौद्धिक रुप से मजबूत बनाती है। हरेक बच्चा अपने जीवन में कुछ अलग करने का सपना रखता है। शिक्षा लोगों के मस्तिष्क को उच्च स्तर पर विकसित करने का कार्य करती है और समाज में लोगों के बीच सभी भेदभावों को हटाने में मदद करती है। शिक्षा हमें अच्छा अध्ययन कर्ता बनने में मदद करती है और जीवन के हर पहलू को समझने के लिए सूझ-बूझ को विकसित करती है। शिक्षा सभी मानव अधिकारों, सामाजिक अधिकारों, देश के प्रति कर्तव्यों और दायित्वों को समझने में भी हमारी सहायता करती है। शिक्षा का हमारे जीवन में अत्याधिक महत्तव है।

SubQuestion No : 19

Q.19 हर एक बच्चा क्या सपना रखता है?

Ans
1. अनुशासन को मिटाने में
2. दायित्व पूर्ण करने, में सफल होने में
3. कर्तव्य पालन का
4. जीवन में कुछ अलग करने का

Question ID : **71939923348**

Comprehension:

एक गद्यांश दिया गया है। गद्यांश के आधार पर प्रश्न दिए गए हैं। गद्यांश को ध्यानपूर्वक पढ़ें तथा प्रत्येक प्रश्न के चार विकल्पों में से सही विकल्प चुने।

बेहतर शिक्षा सभी के लिए जीवन में आगे बढ़ने और सफलता प्राप्त करने के लिए बहुत आवश्यक है। यह हम में आत्मविश्वास विकसित करने के साथ ही हमारे व्यक्तित्व निर्माण में भी सहायता करती है। स्कूली शिक्षा जीवन में महान भूमिका निभाती है। पूरे शिक्षा तंत्र को प्राथमिक शिक्षा, माध्यमिक शिक्षा और उच्च शिक्षा जैसे तीन भागों में बाँटा गया है। शिक्षा के सभी स्तर अपना एक विशेष महत्तव व स्थान रखते हैं। आज के इस प्रतियोगी संसार में, सभी के लिए शिक्षा प्राप्त करना बहुत आवश्यक है। उच्च शिक्षा का महत्व नौकरी और अच्छा पद प्राप्त करने के लिए बहुत अधिक बढ़ गया है। उचित शिक्षा भविष्य में आगे बढ़ने के लिए बहुत से रास्तों का निर्माण करती है। यह हमारे ज्ञान के स्तर, तकनीकी कौशल और नौकरी में उच्च पद को प्राप्त करने के द्वारा हमें सामाजिक, मानसिक और बौद्धिक रुप से मजबूत बनाती है। हरेक बच्चा अपने जीवन में कुछ अलग करने का सपना रखता है। शिक्षा लोगों के मस्तिष्क को उच्च स्तर पर विकसित करने का कार्य करती है और समाज में लोगों के बीच सभी भेदभावों को हटाने में मदद करती है। शिक्षा हमें अच्छा अध्ययन कर्ता बनने में मदद करती है और जीवन के हर पहलू को समझने के लिए सूझ-बूझ को विकसित करती है। शिक्षा सभी मानव अधिकारों, सामाजिक अधिकारों, देश के प्रति कर्तव्यों और दायित्वों को समझने में भी हमारी सहायता करती है। शिक्षा का हमारे जीवन में अत्याधिक महत्तव है।

SubQuestion No : 20

Q.20 पूरे शिक्षा तंत्र को कितने भागों से बाँटा गया है?

Ans
1. पाँच
2. दो
3. चार
4. तीन

Teachingninja.in

Question ID : **71939923346**

Section : **Discipline1**

Q.1 **_____ refers to 'a set of norms' applied to various aspects of human behaviour regulated by well established, easily recognized and relatively stable norms for smooth functioning of society and social relations.**

Ans
1. Private institution
2. Democratic institution
3. Capital institution
4. Social institutions

Question ID : **71939923361**

Q.2 **In which of the following stages the children can think abstractly according to Piaget's Theory?**

Ans
1. Concrete operations stage
2. Pre-operational stage
3. Formal operations stage
4. Sensory motor stage

Question ID : **71939923357**

Q.3 **Which of the following Cognitive Research Trust (CORT) tool allows the individuals to choose from a number of different possibilities and alternatives?**

Ans
1. First Important Priorities (FIP)
2. Alternatives, Possibilities, Choices (APC)
3. Plus, Minus, Interesting (PMI)
4. Consider All Factors (CAF)

Question ID : **71939923354**

Q.4 **Who considered economy as the basic structure for getting power and dominance in society?**

Ans
1. Karl Marx
2. Paulo Freire
3. Pierre Bourdieu
4. John Dewey

Question ID : **71939923363**

Q.5 **Which of the following plays a role in influencing the concept formation under self concept?**

I. Relationship with the family members
II. Memorization skills
III. Ordinal position

Ans
1. Both II and III
2. I, II and III
3. Both I and III
4. Both I and II

Teachingninja.in

Question ID : **71939923360**

Q.6 Which of the following is/are rights of children?

I. To get proper health services
II. Right of life
III. To be cared for by the parents
IV. To get basic education in mother tongue

Ans
1. I, II and III
2. II, III and IV
3. I, II and IV
4. I, II, III and IV

Question ID : **71939923356**

Q.7 The language development of the children begins from _____ .

Ans
1. the age of 2 years
2. the age of 1 year
3. the birth's cry
4. the age of 5 years

Question ID : **71939923355**

Q.8 Which of the following is NOT a general category of life skills?

Ans
1. Emotional skills
2. Social skills
3. Interaction skills
4. Thinking skills

Question ID : **71939923364**

Q.9 Who considered economy as the basic structure of any society on which other institutions are dependent?

Ans
1. Karl Marx
2. Talcott Parsons
3. Emile Durkhiem
4. T.B. Bottomore

Question ID : **71939923369**

Q.10 Which of the following is true about textbooks in India?

I. Textbooks dominates the curriculum
II. Teachers spend most of the class time simplifying it and familiarising students with it

Ans
1. Only II
2. Neither I nor II
3. Only I
4. Both I and II

Question ID : **71939923368**

Q.11 Which sociologist argued that school is a miniature and reflection of society rather than an individual?

Teachingninja.in

Ans 1. Emile Durkheim

2. John Dewey

3. Talcott Parsons

4. Karl Marx

Question ID : **71939923362**

Q.12 Which of the following is NOT one of the abilities which underlie critical thinking according to Edward Glaser?

Ans 1. Gather and marshal pertinent information.

2. Ignore unstated assumptions and values.

3. Appraise evidence and evaluate statements.

4. Recognise problems.

Question ID : **71939923352**

Q.13 Which of the following is true according to Right to Education Act, 2009?

I. Curriculum should confirm the values enshrined in constitution
II. A child is required to pass 1 board examination before completion of elementary education

Ans 1. Only II

2. Neither I nor II

3. Only I

4. Both I and II

Question ID : **71939923365**

Q.14 Which of the following statement is/are true?

I. Learning happens in formal and informal conditions
II. Learning modifies/Changes the behaviour
III. Learning is a process of interacting with environment

Ans 1. I, II and III

2. Both I and II

3. Both II and III

4. Both I and III

Question ID : **71939923367**

Q.15 Which of the following factors affect the self concept?

I. Names and nicknames
II. Success or failures
III. Intelligence
IV. Social acceptance

Ans 1. I, III and IV

2. II, III and IV

3. I, II and III

4. I, II, III and IV

Question ID : **71939923351**

Teachingninja.in

Q.16 What kind of education is produced by human beings based on cut-and-dried principles?

Ans
1. Both efficient and creative
2. efficient
3. Neither efficient nor creative
4. creative

Question ID : **71939923370**

Q.17 Which of the following is/are tools of Cognitive Research Trust (CORT)?

I. APC = Alternatives, Possibilities, Choices
II. PMI = Plus, Minus, Interesting (ideas)
III. CAF = Consider All Factors

Ans
1. I, II and III
2. Both II and III
3. Both I and III
4. Both I and II

Question ID : **71939923353**

Q.18 Which of the following is NOT one of the stages of Information Process Theory?

Ans
1. Manipulation of information
2. Retrieval of relevant information from memory
3. Using selected information
4. Sensory processing

Question ID : **71939923358**

Q.19 Which of the following is NOT one of the characteristics found in a creative thinker?

Ans
1. Enjoys challenge
2. Sees problem as interesting
3. Gets easily demotivated
4. Seeks problem

Question ID : **71939923359**

Q.20 Which article of Indian Constitutions guarantees some fundamental right to every arrested person?

Ans
1. 42
2. 22
3. 8
4. 58

Question ID : **71939923366**

Section : **Discipline2**

Q.1 Numbers based on ten digits i.e. 0, 1, 2, 3, 4, 5, 6, 7, 8 and 9 was basically designed by _____ .

Ans
1. Americans

Teachingninja.in

2. Indians

3. Arabians

4. Portuguese

Question ID : **71939923390**

Q.2 Which of the following type of school environment will make education more effective and will be conducive to learning?

Ans 1. In the extreme heat and in the crowded room the children are sweating and making noise

2. The classroom is small with inadequate space for free movement

3. The teacher is shouting to maintain discipline in the class

4. The walls of the classroom are tastefully decorated with learning material

Question ID : **71939923372**

Q.3 What is/are the characteristics of a good teaching-learning material?

I. The material should have utilitarian value
II. The TLM should be light weight, safe and sturdy
III. Familiarity of TLMs will help to introduce new concepts

Ans 1. I, II and III

2. I and II

3. II and III

4. I and III

Question ID : **71939923386**

Q.4 Which of the following learning practice adopts learning-centred educational practice?

I. On-site field experiences
II. Synchronous interactive learning activities
III. Problem based inquiry learning

Ans 1. I and III

2. I, II and III

3. II and III

4. I and II

Question ID : **71939923382**

Q.5 What is the role of a teacher in Problem Solving method of teaching-learning process?

I. Create fear-free atmosphere in the class.
II. Help the student in analyzing the problem.
III. Help students to develop critical thinking, open mindedness and spirit of enquiry and discovery.

Ans 1. I and III

2. I and II

3. II and III

4. I, II and III

Question ID : **71939923375**

Q.6 Which of the following restricts the versatility of language and its usage?

I. Ordinary people's opinion is, that language is only a means of communication

Teachingninja.in

II. The view that the "speech community" is an integral part of language and its usage
III. The linguist's opinion that language is a paring of grammar and a dictionary

Ans
1. I and II
2. I and III
3. II and III
4. I, II and III

Question ID : **71939923387**

Q.7 Which of the following are the results of linguistic exchange between languages of different families?

I. Echo words
II. Post positions
III. Exactly same words in all the Indian languages
IV. Reduplicated words

Ans
1. I, II and IV
2. I, II and III
3. I and II
4. I and IV

Question ID : **71939923389**

Q.8 Which of the following social skills are necessary in a child for using Co - operative learning method?

I. Leadership skill
II. Conflict management skill
III. Decision-making skill
IV. Trust-building skill

Ans
1. I, II, III and IV
2. I, II and III
3. II, III and IV
4. I, III and IV

Question ID : **71939923383**

Q.9 Collaborative group work is important for enhancing pupil participation. Which of the following are key features of effective group work discussions?

I. Pupils asking question
II. Pupils actively and persistently seeking help from peers

Ans
1. Only I
2. Only II
3. Both I and II
4. Neither I nor II

Question ID : **71939923374**

Q.10 _____ is a qualitative approach, analyzing students' talk in response to a place in literature or a primary source in history.

Ans
1. Learner centred learning
2. Learning centred learning
3. Co - operative learning
4. Collaborative learning

Teachingninja.in

Question ID : **71939923384**

Q.11 Which of the following statement regarding teaching-learning process is correct?

I. In a teacher centered classroom the students are active learners.
II. Constructivist learning and teaching considers student as passive learners and teacher facilitates the process of knowledge construction by the students.

Ans
1. Both I and II
2. Only I
3. Neither I nor II
4. Only II

Question ID : **71939923378**

Q.12 Which of the following is/are the advantages of demonstration method of teaching?

I. It stimulates learning and attempts to retain students interest
II. It reduces distraction and promotes sustained attention among the students and paves way for useful learning
III. During the demonstration the doubts of the students are cleared by the teacher then and there.

Ans
1. II and III
2. I and III
3. I, II and III
4. I and II

Question ID : **71939923379**

Q.13 Who is a true teacher?

Ans
1. Who is free from compulsions of the society
2. Who has built an impressive educational organization
3. Who is bound to an ideal or a belief
4. Who uses teaching as a means of acquiring position or authority

Question ID : **71939923371**

Q.14 Which teaching approach is based on the belief that "the teacher knows all that a learner is required to know"?

Ans
1. Constructivist approach
2. Teacher centered approach
3. Subject centered approach
4. Learner centered approach

Question ID : **71939923377**

Q.15 Which humanistic psychologists considered learning to be essentially social in nature and educating children in a social environment make them good future citizens?

Ans
1. E.L. Thorndike
2. Carl Rogers
3. B.F. Skinner
4. Paulo Friere

Teachingninja.in

Question ID : **71939923385**

Q.16 Which of the following statement regarding Operant Conditioning by B.F. Skinner is correct?

I. Positive reinforcement occurs when removal of an aversive or unpleasant stimulus following an emitted behaviour strengthens the occurrence of the behaviour
II. Negative reinforcement involves the representation of pleasant stimulus followed by an emitted behaviour which strengthens the occurrence of the behaviour

Ans
1. Neither I nor II
2. Only I
3. Only II
4. Both I and II

Question ID : **71939923376**

Q.17 Which of the following are true regarding the way we speak a language?

I. The way of speaking changes according to the target audience
II. Professional and personal environment seek different way of speaking the same language
III. The way we speak can also influence our physical appearances

Ans
1. II and III
2. I, II and III
3. I and II
4. I and III

Question ID : **71939923388**

Q.18 Which method of teaching is also known as 'Heuristic method'?

Ans
1. Discovery method
2. Lecture method
3. Play-way method
4. Project method

Question ID : **71939923380**

Q.19 As a teacher, which of the following techniques you can adopt in the classroom/school to use imitation for enabling young students to acquire positive and socially desirable behaviour?

I. When any student imitates positive behaviour, try to recognize it and provide verbal praise encouraging him/her to repeat it.
II. While teaching history and social science to students, always highlight the positive aspects of the important characters for imitation by the students.

Ans
1. Only II
2. Neither I nor II
3. Both I and II
4. Only I

Question ID : **71939923373**

Q.20 _____ may be regarded as a link between the personality and cognitive behaviour of the learner.

Ans
1. Learning style
2. Experiences

Teachingninja.in

3. Motivation

4. Learning situation

Question ID : **71939923381**

Section : **Discipline3**

Q.1 **_____ provides a concrete record of the connection perceived by the students, and thus it indicates how the student's knowledge is organised and interconnected.**

Ans 1. Concept map

2. Creative map

3. Concrete map

4. Logical map

Question ID : **71939923393**

Q.2 **About which of the following criteria that was met by Kohlberg's stages of moral development, Kohlberg meant that people do not lose the insights gained at earlier stages but integrate them into new, broader frameworks?**

I. Hierarchic integration
II. Qualitative differences

Ans 1. Only I

2. Only II

3. Both I and II

4. Neither I nor II

Question ID : **71939923408**

Q.3 **"Sum of two natural/whole numbers is also a natural/whole number." This statement represents which of the following property of addition in natural and whole numbers?**

Ans 1. Associative property

2. Commutative property

3. Additive identity in whole numbers

4. Closure property

Question ID : **71939923391**

Q.4 **Choose the word that is opposite in meaning to the given word.**

Favourable

Ans 1. sweet

2. calm

3. inauspicious

4. flexible

Question ID : **71939923401**

Q.5 **A sentence has been given with a blank to be filled with an appropriate word. Choose the correct alternative.**

Not only the soldiers _____ their captain was also captured.

Ans 1. and

Teachingninja.in

2. so

3. if

4. but

Question ID : **71939923407**

Q.6 The approaches of learning must have to address which of the following for the development of creativity among the learners?

I. Freedom to students for questioning and expressing ideas.
II. Active learning and process based assessment.
III. More scope for problem posing and problem solving.

Ans 1. Only II

2. I, II and III

3. Only III

4. Both II and III

Question ID : **71939923398**

Q.7 Choose the word that means the same as the given word.

Compassionate

Ans 1. pitiful

2. small

3. mean

4. concise

Question ID : **71939923403**

Q.8 Seven to eleven year old children watched a model play a bowling game and donate some of the items he won to a "needy children's fund". This above statement will develop which of the following kind of behaviour in these children?

I. Aggression
II. Prosocial behaviour

Ans 1. Both I and II

2. Only I

3. Neither I nor II

4. Only II

Question ID : **71939923410**

Q.9 Which of the following is/are the property (ies) of multiplication in integers?

I. Multiplication is associative
II. Multiplication is closed
III. Multiplication distributes over addition

Ans 1. Only III

2. I, II and III

3. Both I and II

4. Both II and III

Question ID : **71939923396**

Teachingninja.in

Q.10 Which of the following is/are the steps of Interpretation construction design model?

I. Contextualization
II. Cognitive apprenticeship
III. Collaboration

Ans
1. Only III
2. Both I and II
3. Both II and III
4. I, II and III

Question ID : **71939923395**

Q.11 _____ was/were a simple apparatus, invented by B.F Skinner, which permitted a pupil to read a brief passage, answer questions and then, by turning a knob, see if the pupil was correct.

I. teaching machine
II. learning machine

Ans
1. Only II
2. Both I and II
3. Only I
4. Neither I nor II

Question ID : **71939923409**

Q.12 In the following question, out of the given four alternatives, select the alternative which best expresses the meaning of the Idiom/Phrase.

To step on someone's toes

Ans
1. everyday without exception
2. to be too shy to speak
3. exactly
4. to hurt his feelings

Question ID : **71939923406**

Q.13 Which of the following statement is not correct about integers?

I. There is no integer which can be said as the greatest. Any big integer you think of, there exists an integer greater than that.
II. Zero (0) is neither positive nor negative

Ans
1. Both I and II
2. Only I
3. Neither I nor II
4. Only II

Question ID : **71939923397**

Q.14 Choose the word that is opposite in meaning to the given word.

Artless

Ans
1. safe
2. destroy
3. crafty
4. machine

Teachingninja.in

Question ID : **71939923402**

Q.15 In the following question, out of the given four alternatives, select the alternative which best expresses the meaning of the Idiom/Phrase.

Turn upside down

Ans
1. search thoroughly
2. ask for help
3. arrive casually
4. clear from the records

Question ID : **71939923405**

Q.16 Which of the following method provides the proof of the problem?

Ans
1. Project method
2. Analytic method
3. Inductive method
4. Synthetic method

Question ID : **71939923399**

Q.17 In the decimal system of numbers, _____ is called the place holder.

Ans
1. 2
2. 3
3. 1
4. 0

Question ID : **71939923392**

Q.18 Choose the word that can substitute the given sentence.

A play with a sad or tragic end

Ans
1. elegy
2. sonnet
3. caption
4. tragedy

Question ID : **71939923404**

Q.19 For which kind of problem in mathematics the method of analysis and synthesis is applied?

Ans
1. If and then
2. Simplify the equation
3. True and false
4. Yes and No

Question ID : **71939923394**

Q.20 Find the part of the given sentence that has an error in it. If there is no error, choose 'No error'.

He was one (1)/ of the best (2)/ maths teacher availability (3)/ No error (4)

Teachingninja.in

Ans 1. 2

2. 3

3. 1

4. 4

Question ID : **71939923400**

Section : **Discipline4**

Q.1 Which of the following statements are correct regarding the NCERT syllabus of EVS?

I. The syllabus is organized not as a list of "topics" but as "themes".
II. The sub - themes allow for a connected and inter - related understanding to develop.
III. The thematic approach helps to bring in perspective from different subjects and disciplines.

Ans 1. Both I and II

2. Both II and III

3. I, II and III

4. Both I and III

Question ID : **71939923413**

Q.2 What is included in stage 1 of productive computer session?

I. Establishment of ground rules.
II. Letting pupils use the computer casually.

Ans 1. Only II

2. Both I and II

3. Only I

4. Neither I nor II

Question ID : **71939923427**

Q.3 Social – Historical theory of cognitive development is related with which of the following?

I. Piaget
II. Vygotsky

Ans 1. Only I

2. Neither I nor II

3. Only II

4. Both I and II

Question ID : **71939923411**

Q.4 By the age of ten, children can _____ .

I. understand abstracts
II. understand symbols

Ans 1. Only II

2. Neither I nor II

3. Both I and II

4. Only I

Teachingninja.in

Question ID : **71939923418**

Q.5 Which of the following statements is/are correct regarding the importance of environment in the development of the child?

I. The immediate environment is the primary context to which the child relates.
II. Valuable learning takes place through interactions with the immediate environment.
III. Environment plays little role in the lives of children.

Ans
1. Both I and II
2. I, II and III
3. Both II and III
4. Both I and III

Question ID : **71939923415**

Q.6 What could be the reason to ask questions from listeners in story-based lessons?

I. To arouse curiosity and motivate.
II. To find out what pupils already know about a topic.

Ans
1. Neither I nor II
2. Only II
3. Only I
4. Both I and II

Question ID : **71939923421**

Q.7 Which of the following is/are aim(s) of teaching learning of EVS?

I. help learners understand environmental issues.
II. promote positive actions.
III. limit children to the textual material.

Ans
1. I, II and III
2. Only III
3. Only I
4. Both I and II

Question ID : **71939923412**

Q.8 Which of the following is/are way(s) of using media as a resource for teaching-learning of EVS?

I. Children can read scientific or environment related stories from magazines newspaper.
II. Children can make poster paintings to express their idea and views on relevant environment concerns.
III. Using 'newspaper cutting' related in EVS students can undertake research work or project an identified theme Resources work or project an identified theme in EVS.

Ans
1. I, II and III
2. Both I and III
3. Both II and III
4. Both I and II

Question ID : **71939923416**

Q.9 What does formulaic language consists of?

I. Social English
II. Professional English

Teachingninja.in

Ans 1. Both I and II

2. Neither I nor II

3. Only II

4. Only I

Question ID : **71939923423**

Q.10 In which activity the language is the pupil's own language, no matter what their level is?

Ans 1. Delayed copying

2. Straight copying

3. Dictation

4. Free-writing

Question ID : **71939923417**

Q.11 The life cycle of insects and animals come under which cross-curricular link?

Ans 1. Science

2. Geography and the environment

3. Computer

4. History

Question ID : **71939923419**

Q.12 Which of the following is true in context of productive computer session?

I. 'Collate work that has been produced on the computer' comes under stage 3.
II. 'Make sure children stay on the task' comes under stage 1.

Ans 1. Neither I nor II

2. Only II

3. Both I and II

4. Only I

Question ID : **71939923429**

Q.13 What is included in metacognitive strategies?

I. Self-assessment
II. Reviewing

Ans 1. Only II

2. Neither I nor II

3. Only I

4. Both I and II

Question ID : **71939923425**

Q.14 Which of the following is true about language?

I. It provides a bank of memories and symbols inherited from one's fellow speakers and created in one's own lifetime
II. It is a medium through which most knowledge is constructed

Ans 1. Both I and II

2. Only II

Teachingninja.in

3. Only I

4. Neither I nor II

Question ID : **71939923428**

Q.15 Which model can be used to introduce a methodology for story-based work?

Ans 1. Three stage model

2. One stage model

3. Two-stage model

4. Four-stage model

Question ID : **71939923420**

Q.16 Which of the following aspects can be assessed by the teacher through projects on EVS?

I. Presentation quality of the project report
II. Learner's ability to think
III. Learner's ability to analyse
IV. Ability to memorize data

Ans 1. II, III and IV

2. I, II, III and IV

3. I, III and IV

4. I, II and III

Question ID : **71939923414**

Q.17 Which of the following is not a part of Behavioural Role?

Ans 1. To encourage children to transfer learning strategies to the tasks

2. To explicitly demonstrate and model learning strategies

3. To prompt children to use different strategies

4. To set up a collaborative learning environment

Question ID : **71939923426**

Q.18 Which of the following is a part of Procedural Role?

Ans 1. To provide opportunities for self direction and choice

2. To explicitly demonstrate and model learning strategies

3. To encourage discussion about learning

4. To take on a guiding, questioning approach

Question ID : **71939923430**

Q.19 What comes under 'writing at word-level' writing activity?

I. Concept /word webs
II. Friends list

Ans 1. Neither I nor II

2. Both I and II

3. Only I

4. Only II

Question ID : **71939923424**

Teachingninja.in

Q.20 **Which of the following techniques can be used to introduce new vocabulary?**

I. Using objects
II. Referring to illustrations in books

Ans
1. Only I
2. Neither I nor II
3. Only II
4. Both I and II

Question ID : **71939923422**

Section : **Discipline5**

Q.1 **Which of the following statement(s) is/are correct regarding the importance of museums as a learning resource in social science?**

I. Students are able to relate what they have studied in their textbooks which helps in strengthening their knowledge.
II. A visit to the museum can stimulate a sense of inquiry among the students.
III. Museum can act as a visual aid for the students to learn.
IV. Museum visit can inculcate an attitude of disinterest among the students while learning social science.

Ans
1. I, II, III and IV
2. II, III and IV
3. I, II and III
4. I, III and IV

Question ID : **71939923432**

Q.2 **If the data containing few distinct values is arranged in ascending order or descending order, then that data is known as _____ .**

I. Raw data
II. Arrayed data

Ans
1. Only I
2. Neither I nor II
3. Only II
4. Both I and II

Question ID : **71939923441**

Q.3 **A table is sold for Rs. 12000. If marked price of table is Rs. 15000, then what will be the discount percentage?**

Ans
1. 28 percentage
2. 20 percentage
3. 15 percentage
4. 25 percentage

Question ID : **71939923437**

Q.4 **Which of the following is true about traditional assessment?**

I. Based on medical model
II. Procedures are inoculated to curriculum

Teachingninja.in

Ans 1. Only II

2. Both I and II

3. Only I

4. Neither I nor II

Question ID : **71939923450**

Q.5 The value of the unknown which makes the linear equation a true statement is called the solution or _____ of the equation.

Ans 1. Square root

2. Root

3. Root mean

4. Cube root

Question ID : **71939923442**

Q.6 Which of the following techniques can be used to introduce new vocabulary?

I. Guessing from context
II. Sorting

Ans 1. Neither I nor II

2. Only I

3. Only II

4. Both I and II

Question ID : **71939923431**

Q.7 Which of the following is/are traditional approach/approaches adopted by social scientists in understanding political science?

I. More philosophical in nature.
II. Insist on quantitative and inductive approach. Aim at making politics a scientific body of knowledge.
III. Concentrates on formal apparatus of politics : government, institutions, constitutions etc.

Ans 1. Both I and II

2. Both I and III

3. I, II and III

4. Both II and III

Question ID : **71939923435**

Q.8 The teacher wants to explain 'Laws of Reflection' in the chapter 'light'. Which of the following learning activities can be conducted by the teacher in the class for this purpose?

I. Draw a diagram on the chalkboard or display a chart and explain
II. Demonstrate the experiment to prove the law and ask students to observe the demonstration

Ans 1. Neither I nor II

2. Both I and II

3. Only II

4. Only I

Question ID : **71939923448**

Teachingninja.in

Q.9

Ans 1.

2.

3.

4.

Question ID : **71939923438**

Q.10 Which of the following is/are NOT similarity/similarities between social sciences and social studies?

Ans 1. Both are the outcomes of same genus/parenthesis

2. Human relationship is the common denominator in case of both of them

3. Both share a common body of course contents

4. Both are concerned with practical aspects of human affairs

Question ID : **71939923433**

Q.11 Which of the following is an appropriate example of using community resources to make a social science class more learner - centered?

Ans 1. The teacher can ask the students to prepare projects on complex issues of social science.

2. The teacher can ask the students to participate in community cultural programmes

3. The teacher can take a test on social science topics which involves communities.

4. The teacher can ask any one student to read about the importance of community.

Question ID : **71939923436**

Q.12 Which of the following is true about integrated education?

I. Learning problems are considered to be due to defect in the student
II. No change in existing mainstream environment

Ans 1. Both I and II

2. Neither I nor II

3. Only I

4. Only II

Question ID : **71939923449**

Q.13 _____ is the product of the maximum number of each prime factor that occurs in either of the numbers.

Ans 1. Unit digit

2. Least common multiple

3. Highest common factor

4. Multiples

Question ID : **71939923439**

Q.14 Which of the following is correct about the S-A-S postulate of congruence of triangles?

Ans 1. If two sides of one triangle are congruent to the corresponding sides of other triangle and the angles include between them are congruent, then two triangles are congruent

2. If the hypotenuse and one side of one triangle are respectively congruent to the hypotenuse and the corresponding side of the other triangle, then two right angled triangles are congruent

Teachingninja.in

3. If two angles of one triangle are congruent to the corresponding angles of the other triangle and the sides included between them are congruent, then two triangles are congruent

4. If three sides of one triangle are congruent to the corresponding sides of the other triangle, then two triangles are congruent

Question ID : **71939923440**

Q.15 Which of the following can be an effective teaching - learning strategy while teaching history to the learners?

Ans
1. Teaching Revolt of 1857 by providing all facts and figures about it to the learner
2. Teaching Quit India Movement through story telling
3. Giving lengthy assignment to the learners on various topics of Indian History
4. Asking the students to memorize the chronology of important events in History

Question ID : **71939923434**

Q.16 Which of the following activity is involved in the education stage of pedagogical analysis?

Ans
1. Giving feedback
2. Determining the tools to check for achievement of the intended learning outcomes
3. Stating learning outcomes
4. Identifying types of learning

Question ID : **71939923447**

Q.17 Which of the following statements regarding expository approach of teaching science is/are correct?

I. Teaching learning process is totally controlled by the teacher.
II. It is a deductive thinking where in abstract content is differentiated by the teacher giving appropriate examples to the students.

Ans
1. Neither I nor II
2. Only I
3. Only II
4. Both I and II

Question ID : **71939923444**

Q.18 In which of the following teaching method of science, rules, generalizations and principles are provided to the students and then they are asked to verify them with the help of particular examples?

I. Inductive reference
II. Deductive reference

Ans
1. Only I
2. Both I and II
3. Only II
4. Neither I nor II

Question ID : **71939923443**

Q.19 Which of the following statements regarding methods used in discovery approach to teaching science in teaching-learning process is/are correct?

I. Open discovery method is used by scientists.
II. Teachers use guided discovery method while teaching science to the students.

Teachingninja.in

Ans 1. Both I and II

2. Only I

3. Neither I nor II

4. Only II

Question ID : **71939923445**

Q.20 In order to make the practical work most effective, which of the following points, a science teacher must always keep in view?

I. Classroom Environment
II. Organising physical environment
III. Display students work creatively

Ans 1. I and III

2. I, II and III

3. I and II

4. II and III

Question ID : **71939923446**

Teachingninja.in